I can recall doubles.

Draw dots on the right side of each ladybird to match the left side.
Then add the dots together.

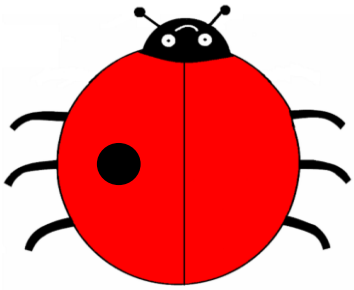 **1 + 1 =**	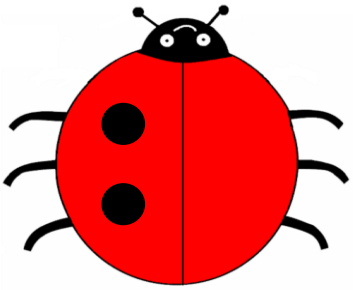 **2 + 2 =**	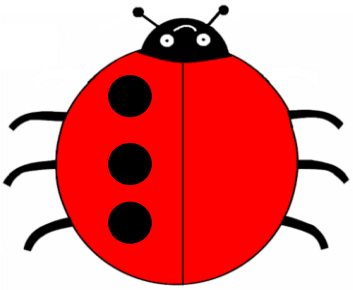 **3 + 3 =**
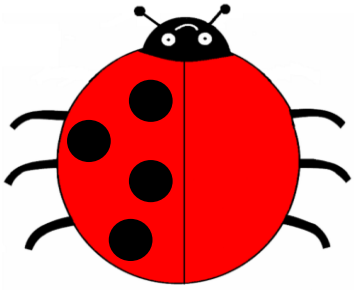 **4 + 4 =**	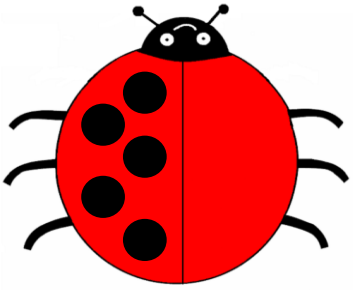 **5 + 5 =**	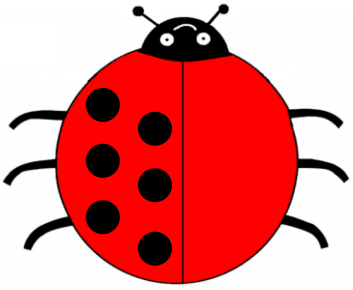 **6 + 6 =**
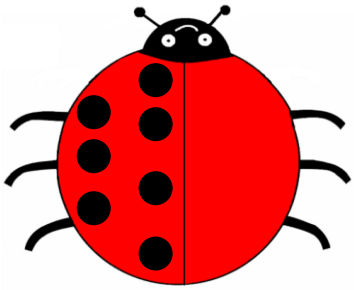 **7 + 7 =**	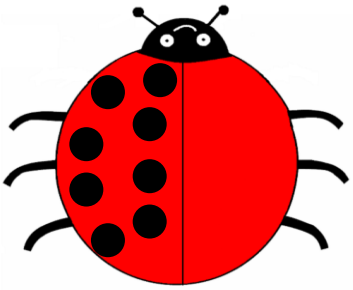 **8 + 8 =**	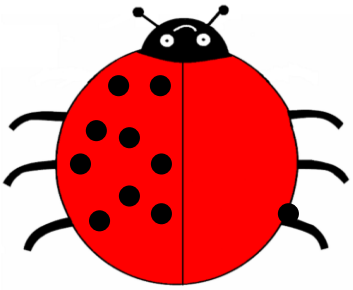 **9 + 9 =**
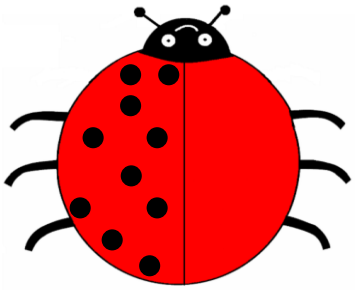 **10 + 10 =**		

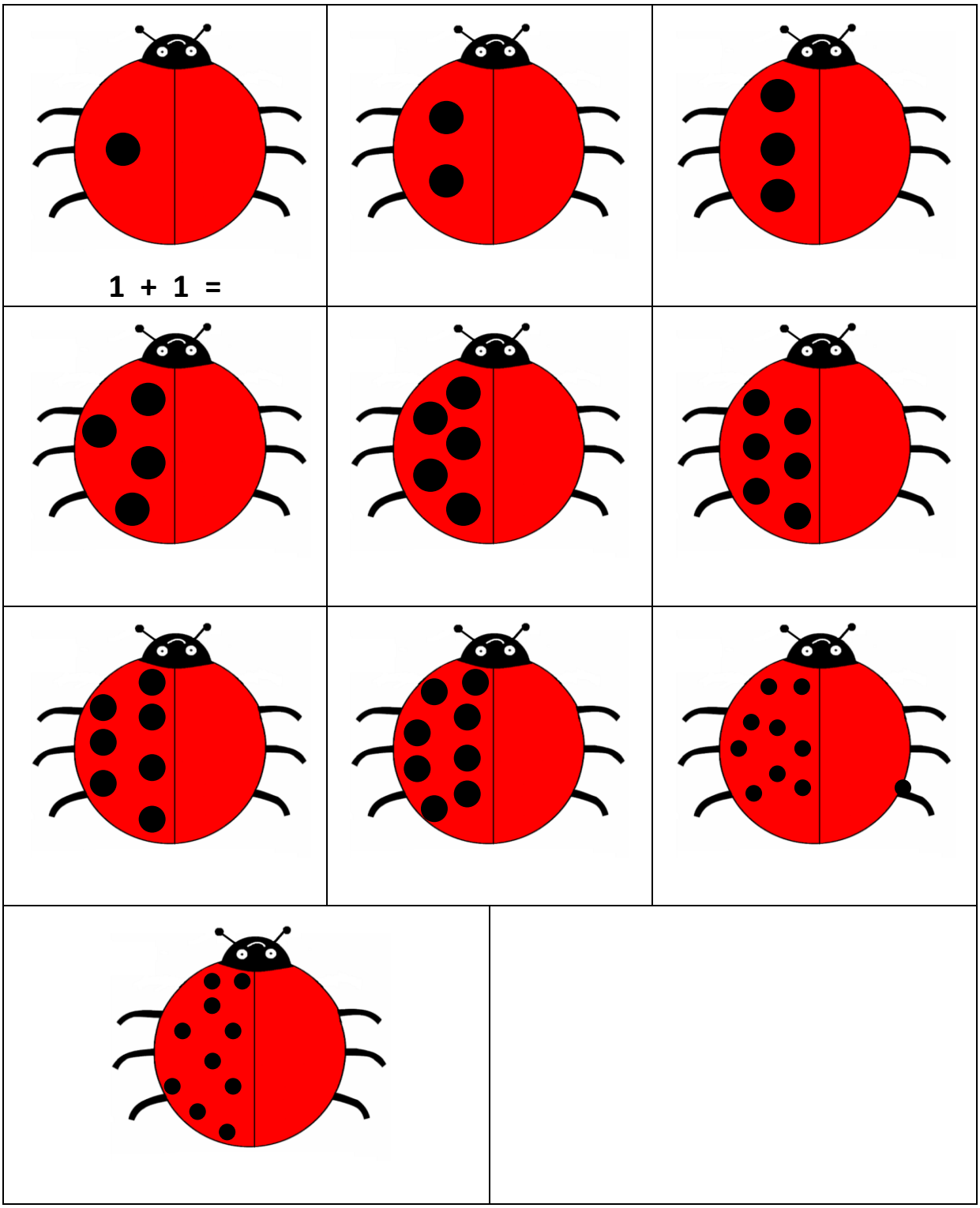

I can recall doubles.

Draw dots on the right side of each ladybird to match the left side.
Then add the dots together and write a number sentence.

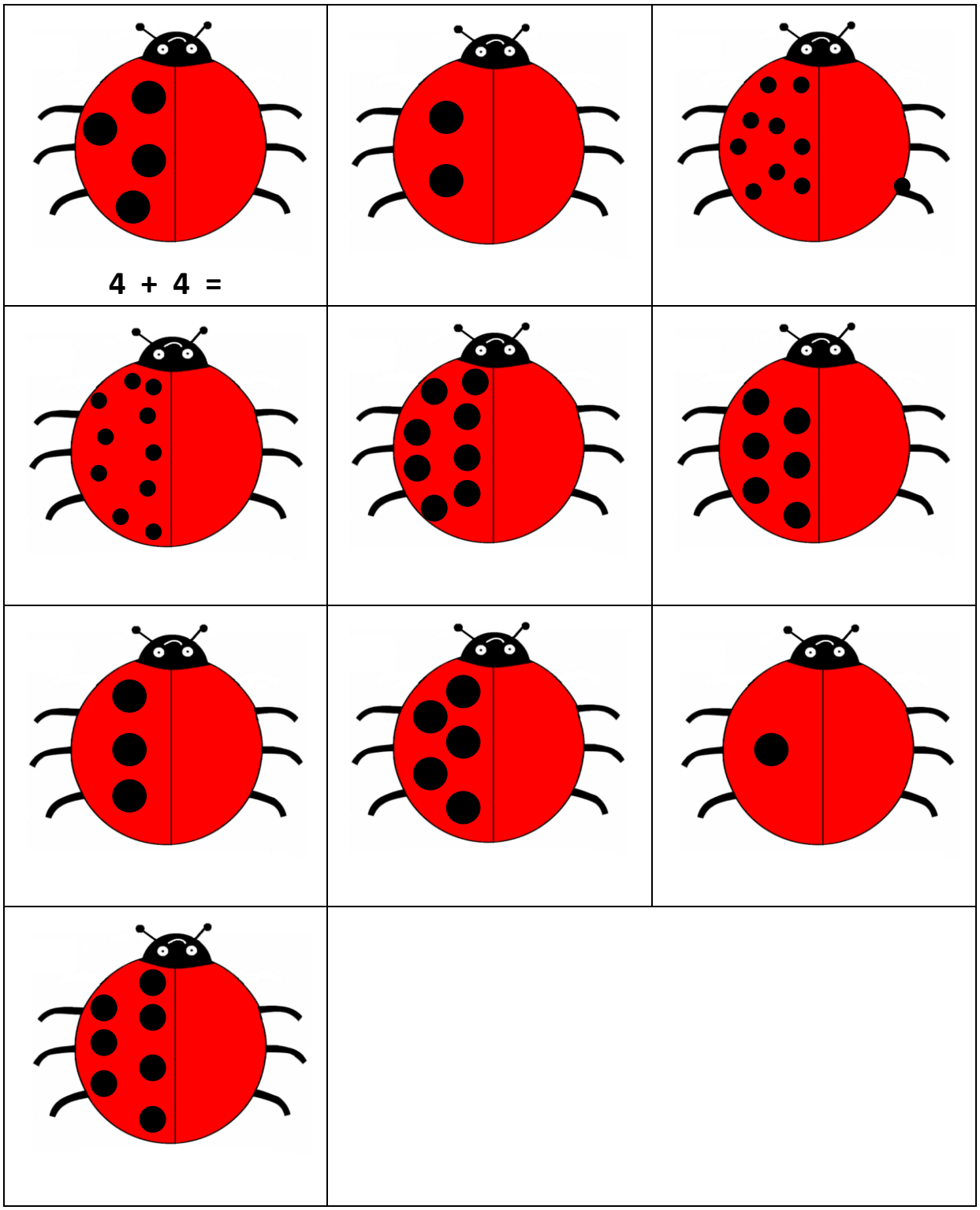

I can recall doubles.

Draw dots on the right side of each ladybird to match the left side.
Then add the dots together and write a number sentence.